Class 4 online learning: Tuesday 1st February

If you are feeling well enough today, have a go at the online learning below! Try to also complete 20 minutes of reading if you can, but make sure you get plenty of rest. That takes priority. If you do complete the online learning today, please get in touch and send in images via ClassDojo; I would love to see how you have found the tasks!

Take care,

Miss Secker 😊

Morning activities

Morning starter

Complete some quiet reading to start off your morning.

Maths

O LO: Can I practice mental arithmetic paper style questions?

Take a look at the test paper style questions below. The answers to each question have been provided but I want you to think about the working out you would need to reach the given answer. Take your time with these and, if you need to use the GCP books from lockdown learning to support, please do.

Here's the answer…How did I get there?

You have been given the answers to each of the questions below. Can you show the working out to show how I got there?

20 5,756 + 8,643 =

14399

1 mark

2 A pack of paper has 150 sheets.

4 children each take 7 sheets.

How many sheets of paper are left in the packet?

Show your method

122

2 marks

23

$$\begin{array}{r} 54 \\ \times \quad 23 \\ \hline \end{array}$$

Show your method

1242

2 marks

27 95% of 240 =

288

1 mark

5 What is 444 minutes in hours and minutes?

7 hours 24 minutes

1 mark

15

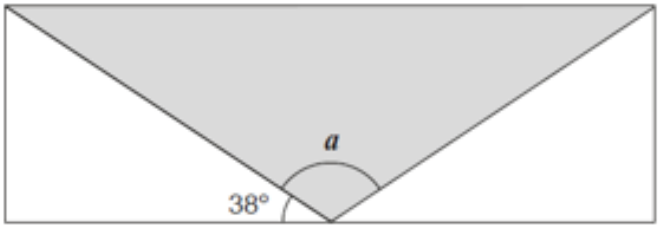

A shaded **isosceles** triangle is drawn inside a rectangle.

Not to scale

Calculate the size of angle a.

Show your method

a is 104 °

2 marks

32 $\frac{2}{5} \div 2 =$

$\frac{1}{5}$

1 mark

33 $1\frac{1}{5} - \frac{1}{4} =$

$\frac{19}{20}$

1 mark

16 Large pizzas cost £8.50 each.

Small pizzas cost £6.75 each.

Five children together buy one large pizza and three small pizzas.

They share the cost equally.

How much does each child pay?

Show your method

£5·75

2 marks

Guided reading

Please read aloud for at least 20 minutes this morning, either to an adult or to yourself. Then, you can practice your 2x tables using Sumdog. The game should pop up when you log in as it is now set up.

English

O LO: Can I answer some SPaG questions to indicate my understanding?

Attempt the questions below to check your understanding of SPaG.

1 Tick the sentence that must end with a **question mark**.

Tick **one**.

- Why he went there was a mystery ☐
- What he thinks about the problem is anyone's guess ☐
- When are your cousins expected to arrive ☐
- How they would get to the match was unclear ☐

1 mark

2 Insert a **semi-colon** in the correct place in the sentence below.

Come and see me tomorrow I will not have time to see you today.

1 mark

3 Which sentence uses **capital letters** correctly?

Tick **one**.

We went to manchester for Kajal and Jamal's party. ☐

we went to Manchester for Kajal and Jamal's party. ☐

We went to Manchester for Kajal and Jamal's party. ☐

We went to Manchester for Kajal and Jamal's Party. ☐

1 mark

4 The **prefix** mis- can be added to the word read to make the word misread.

What does the word **misread** mean?

Tick **one**.

to read quickly ☐

to read incorrectly ☐

to read again ☐

to read before ☐

1 mark

5 Which **verb form** completes the sentence?

After Disha _____ her medal, she gave a television interview.

Tick **one**.

- is collecting ☐
- had collected ☐
- has collected ☐
- was collecting ☐

1 mark

6 Circle the correct **verb form** in each underlined pair to complete the sentences below.

The last place I saw Jack and Gwen __was / were__ in the playground.

At the museum, there __was / were__ many interesting exhibits.

The bikes __was / were__ lined up for the start of the race.

1 mark

Afternoon activity

Art

O LO: Can I investigate the painting style of Monet and the way in which he captured light reflecting on water?

Firstly, have a read through of the PowerPoint on our class page. Then, pick one of the images on the PowerPoint and see if you can recreate the reflection on water in the image by practicing your shading.